Teken de grafiek die hoort bij de formule.

1) $y = 3x + 1$

2) $y = 3x^2$

3) $v = t - 1$

4) $F = \frac{9}{5}C + 32$

©2021 De Sommenfabriek